What's the time? "quarter past" or "quarter to"

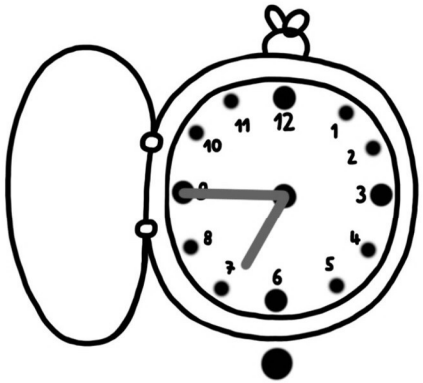

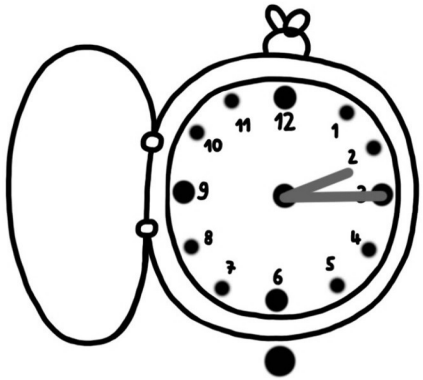

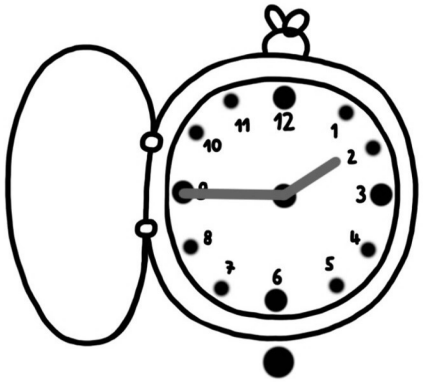

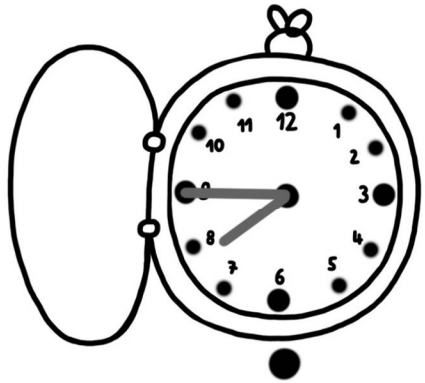

Connect pocket watches and times.

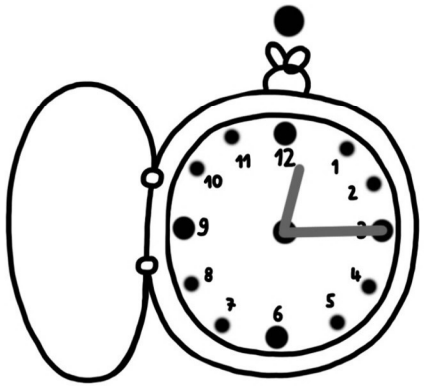

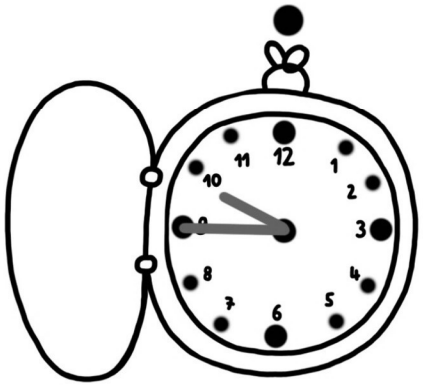

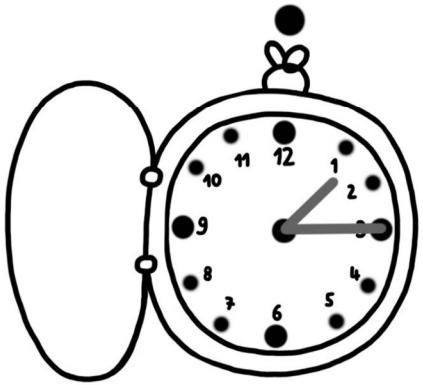

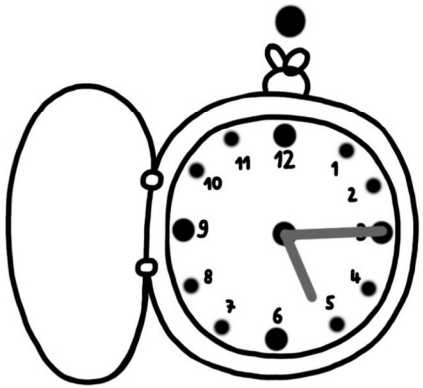

It's quarter past two. It's quarter to two. It's quarter to eight. It's quarter to seven.

It's quarter to ten. It's quarter past five. It's quarter past twelve. It's quarter past one.

SCHULKATER
www.schulkater.de
Die Schriftart 'Grundschrift' entstammt der Lernsoftware Mathematik von Christian Uffi.
www.lernsoftware-mathematik.de/?p=1167
Illustrationen Katharina Naem

What's the time? "quarter past" or "quarter to"

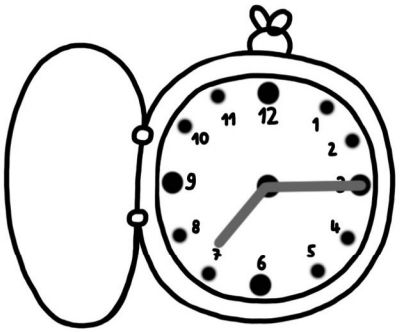

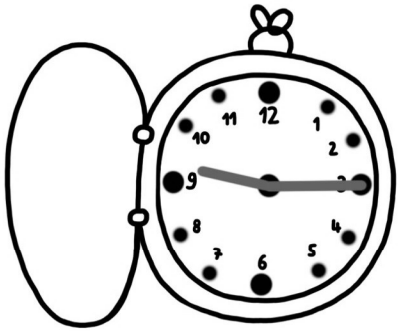

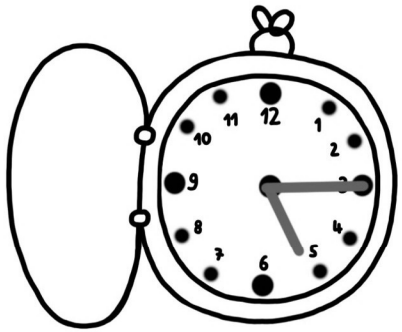

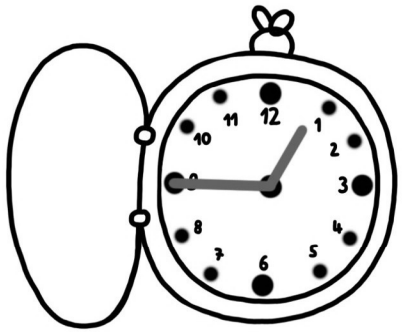

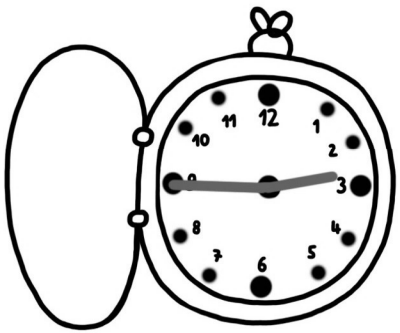

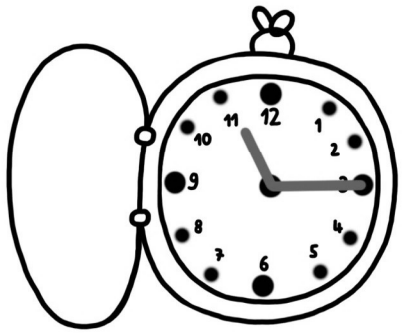

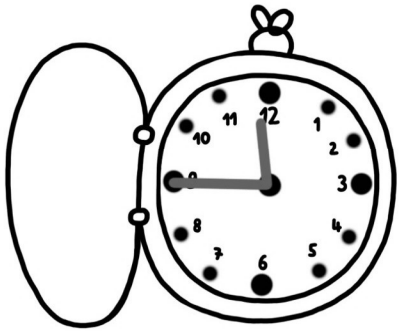

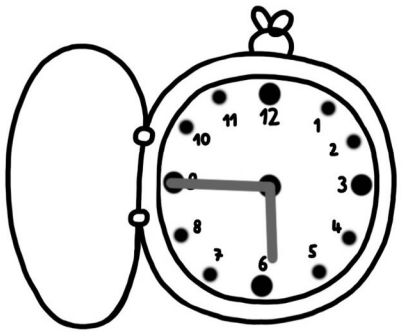

Write the correct time under each pocket watch.

SCHULKATER
www.schulkater.de
Die Schriftart "Grundschrift" entstammt der Lernsoftware Mathematik von Christian Uhff.
www.lernsoftware - mathematik.de/?p = 1167
Illustrationen Katharina Naem