Luftballonminusaufgaben zum Üben

1.

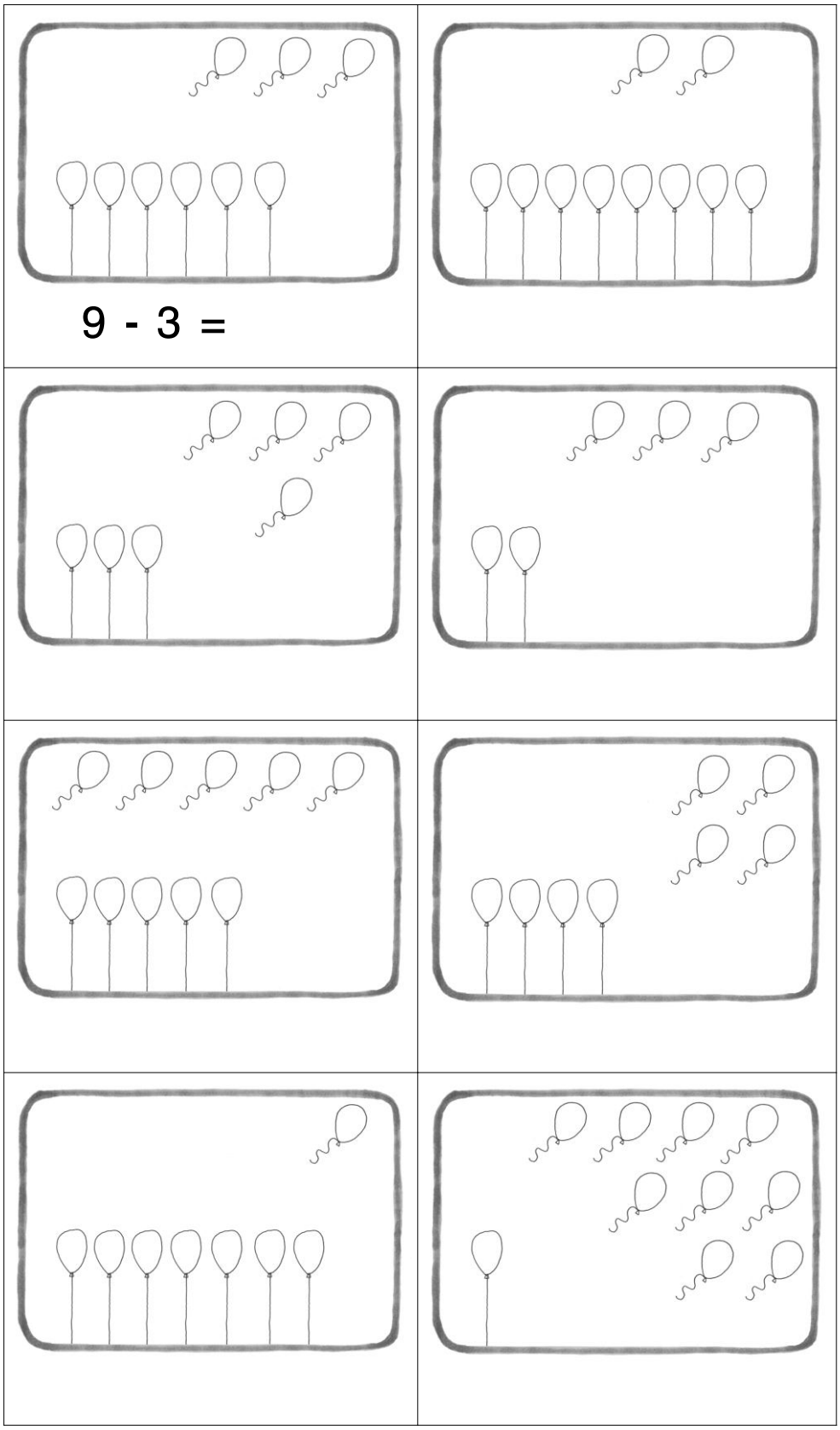

Schreibe die Minusaufgaben unter die Bilder.

Zahlenraum bis 10

SCHULKATER
www.schulkater.de
Die Schriftart 'Druckschrift BY WOK' entstammt dem kostenlosen Programm 'Lesen Lernen' von Wolfram Esser, www.derwok.de .
Illustrationen Katharina Naem

Luftballonminusaufgaben zum Üben

1.

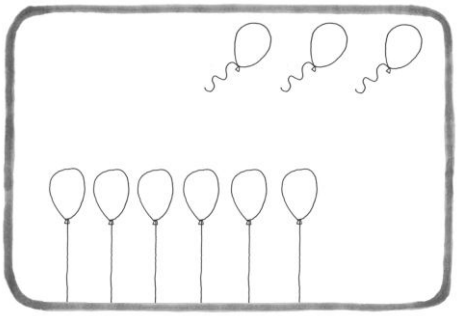

Schreibe die Minusaufgaben unter die Bilder.

9 - 3 = 6

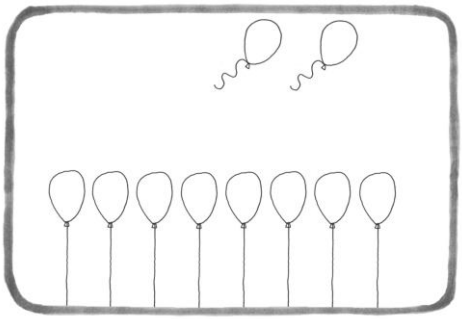

10 - 2 = 8

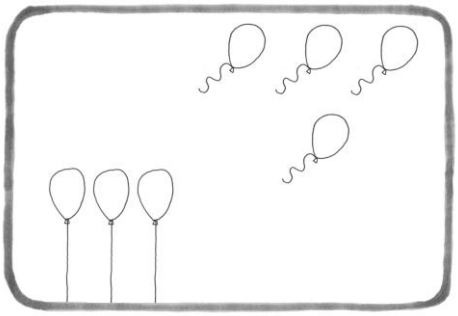

7 - 4 = 3

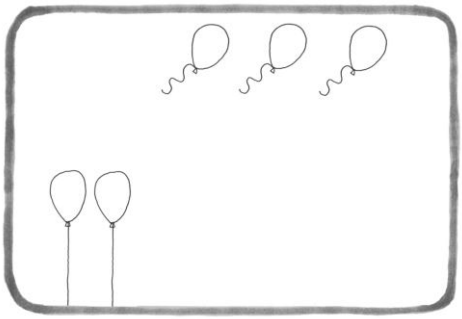

5 - 3 = 2

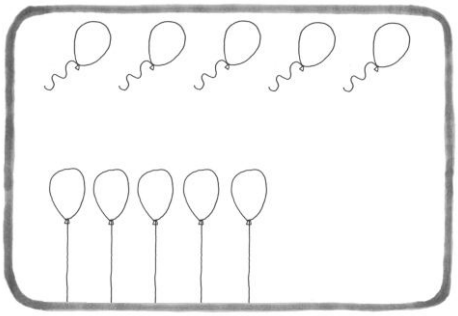

10 - 5 = 5

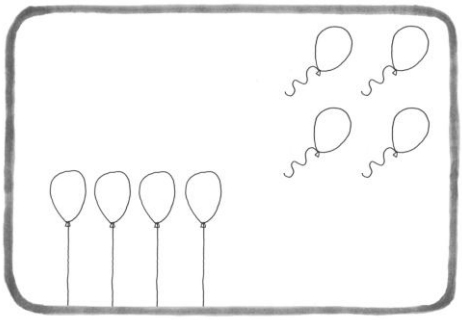

8 - 4 = 4

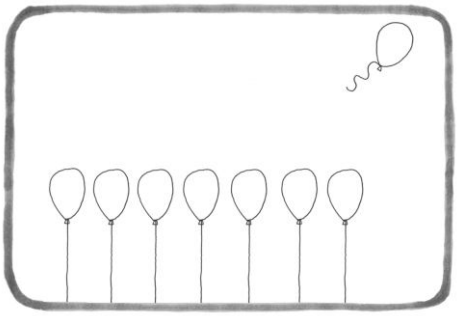

8 - 1 = 7

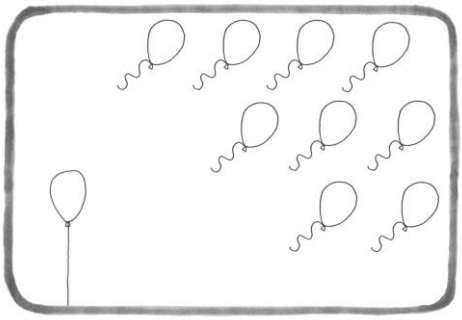

10 - 9 = 1

Lösungen Zahlenraum bis 10

SCHULKATER www.schulkater.de

Die Schriftart 'Druckschrift BY WOK' entstammt dem kostenlosen Programm 'Lesen Lernen' von Wolfram Esser, www.derwok.de .

Illustrationen Katharina Naem

Luftballonminusaufgaben zum Üben

1.

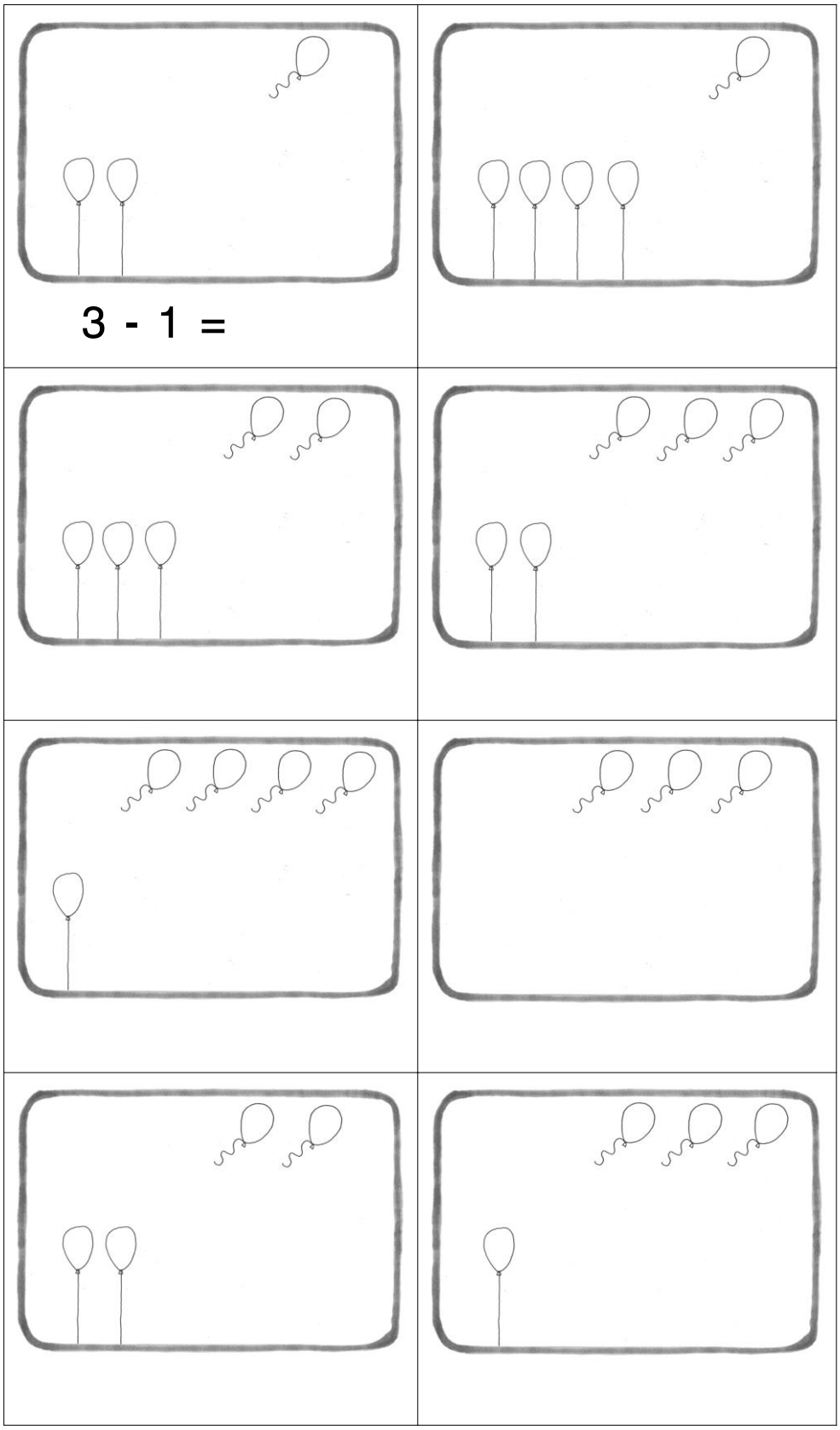

Schreibe die Minusaufgaben unter die Bilder.

Zahlenraum bis 5

SCHULKATER
www.schulkater.de
Die Schriftart 'Druckschrift BY WOK' entstammt dem kostenlosen Programm 'Lesen Lernen' von Wolfram Esser, www.derwok.de .
Illustrationen Katharina Naem

Luftballonminusaufgaben zum Üben

1. Schreibe die Minusaufgaben unter die Bilder.

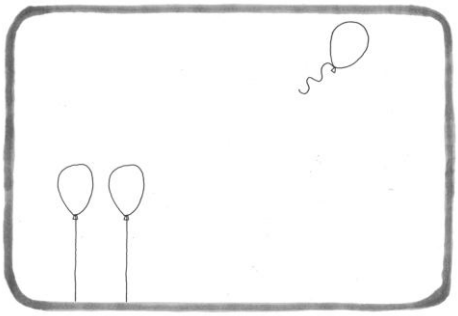 3 - 1 = 2	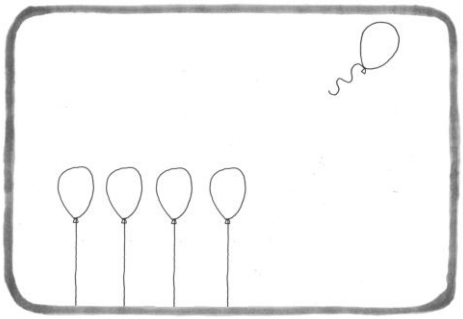 5 - 1 = 4
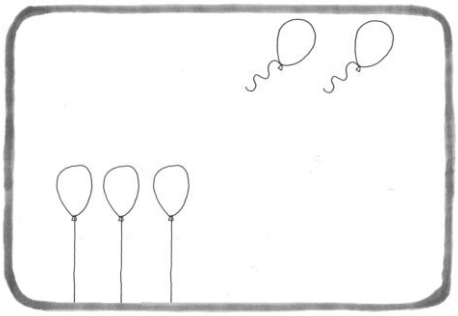 5 - 2 = 3	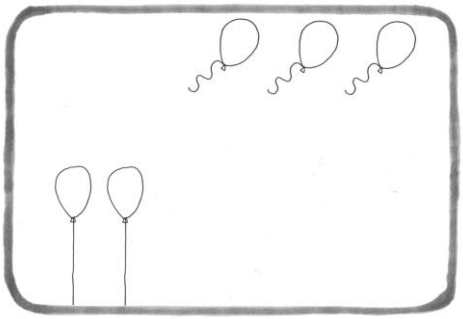 5 - 3 = 2
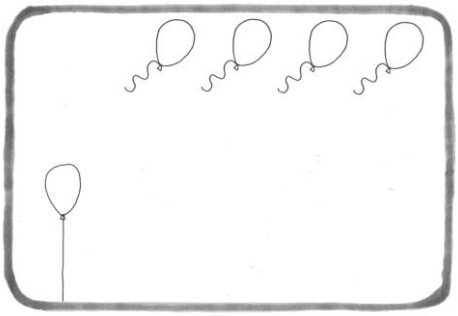 5 - 4 = 1	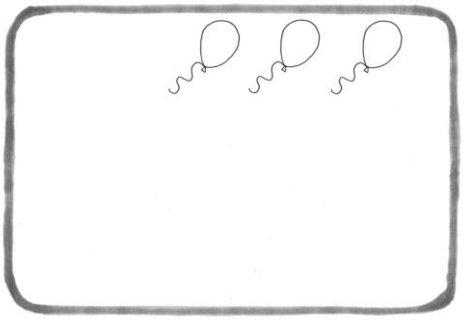 3 - 3 = 0
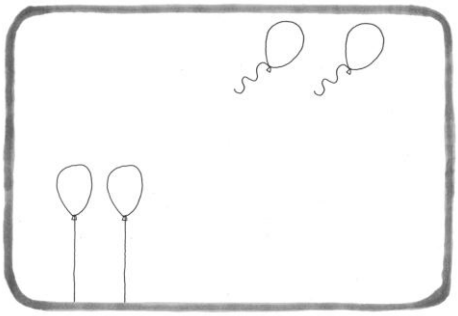 4 - 2 = 2	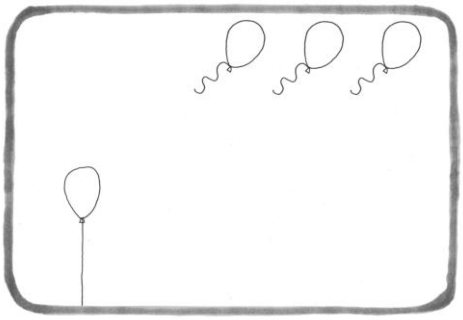 4 - 3 = 1

Lösungen Zahlenraum bis 5

SCHULKATER www.schulkater.de
Die Schriftart 'Druckschrift BY WOK' entstammt dem kostenlosen Programm 'Lesen Lernen' von Wolfram Esser, www.derwok.de .
Illustrationen Katharina Naem

Luftballonminusaufgaben zum Üben

1.

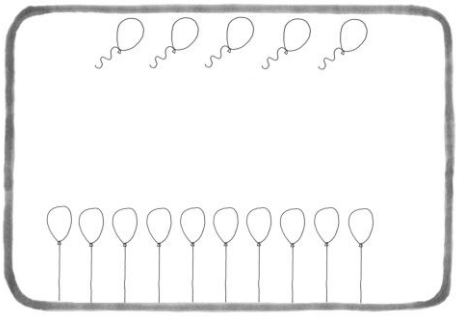

Schreibe die Minusaufgaben unter die Bilder.

15 - 5 =

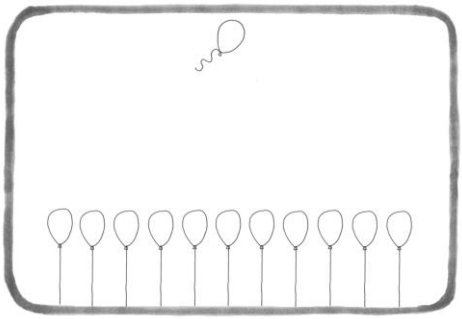

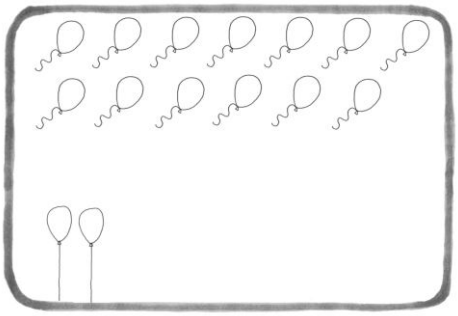

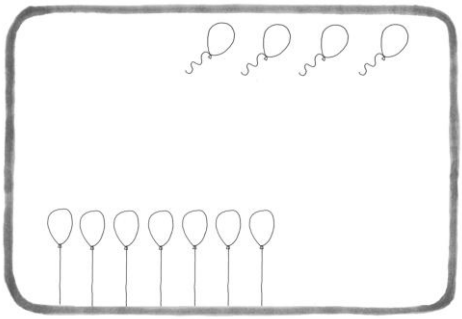

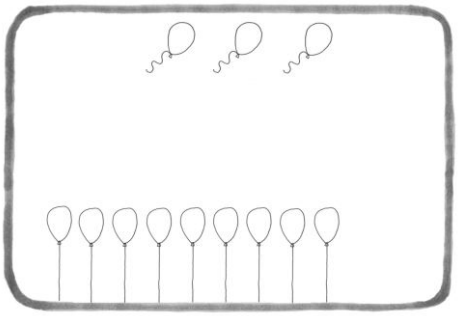

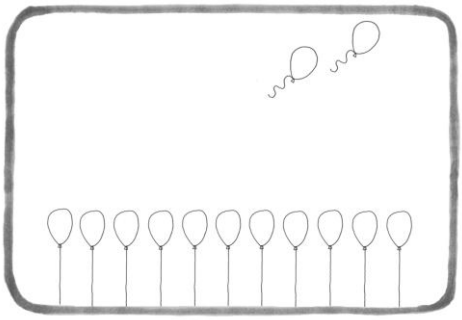

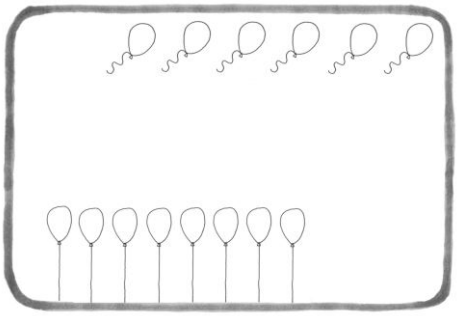

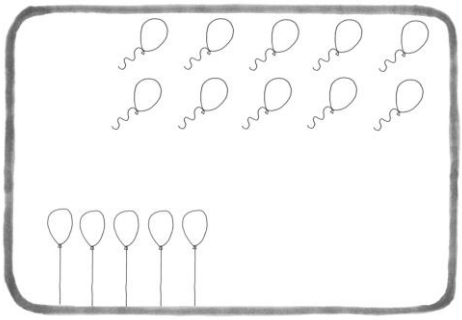

Zahlenraum bis 15

SCHULKATER www.schulkater.de
Die Schriftart 'Druckschrift BY WOK' entstammt dem kostenlosen Programm 'Lesen Lernen' von Wolfram Esser, www.derwok.de .
Illustrationen Katharina Naem

Luftballonminusaufgaben zum Üben

1. Schreibe die Minusaufgaben unter die Bilder.

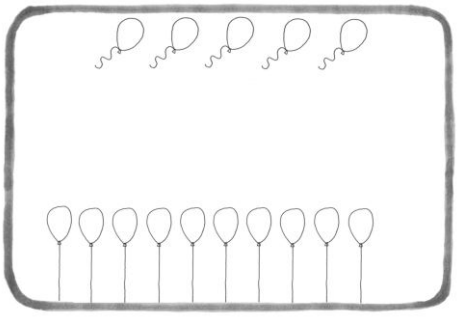 15 - 5 = 10	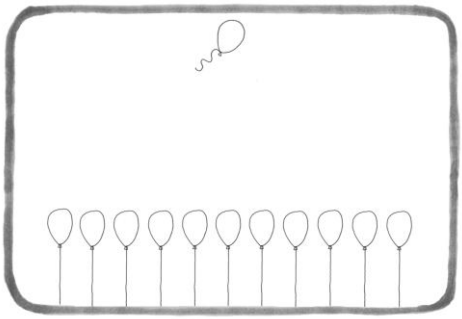 12 - 1 = 11
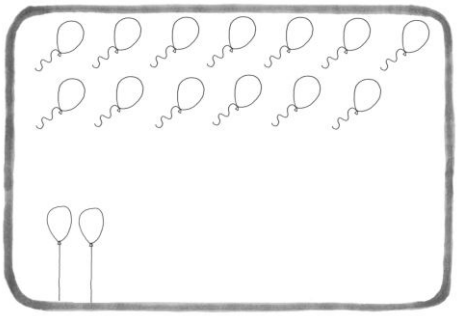 15 - 13 = 2	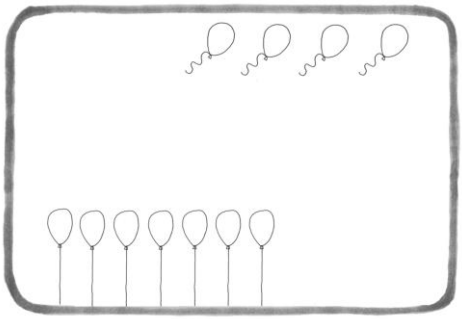 11 - 4 = 7
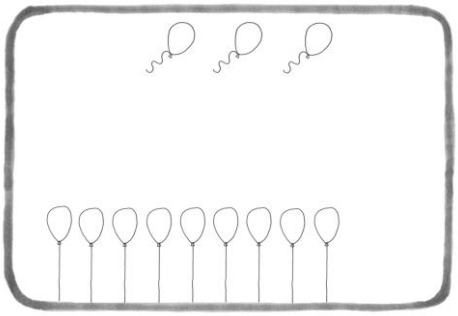 12 - 3 = 9	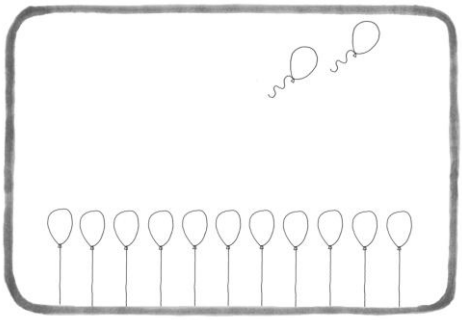 13 - 2 = 11
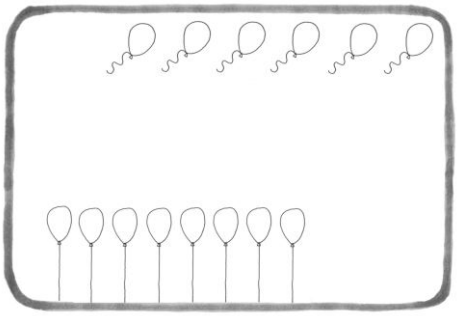 14 - 6 = 8	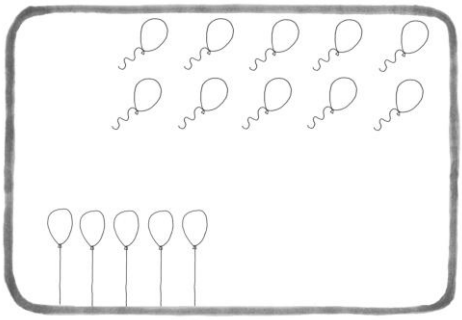 15 - 10 = 5

Lösungen Zahlenraum bis 15

SCHULKATER www.schulkater.de
Die Schriftart 'Druckschrift BY WOK' entstammt dem kostenlosen Programm 'Lesen Lernen' von Wolfram Esser, www.derwok.de .
Illustrationen Katharina Naem