What's the time? – analogues watches

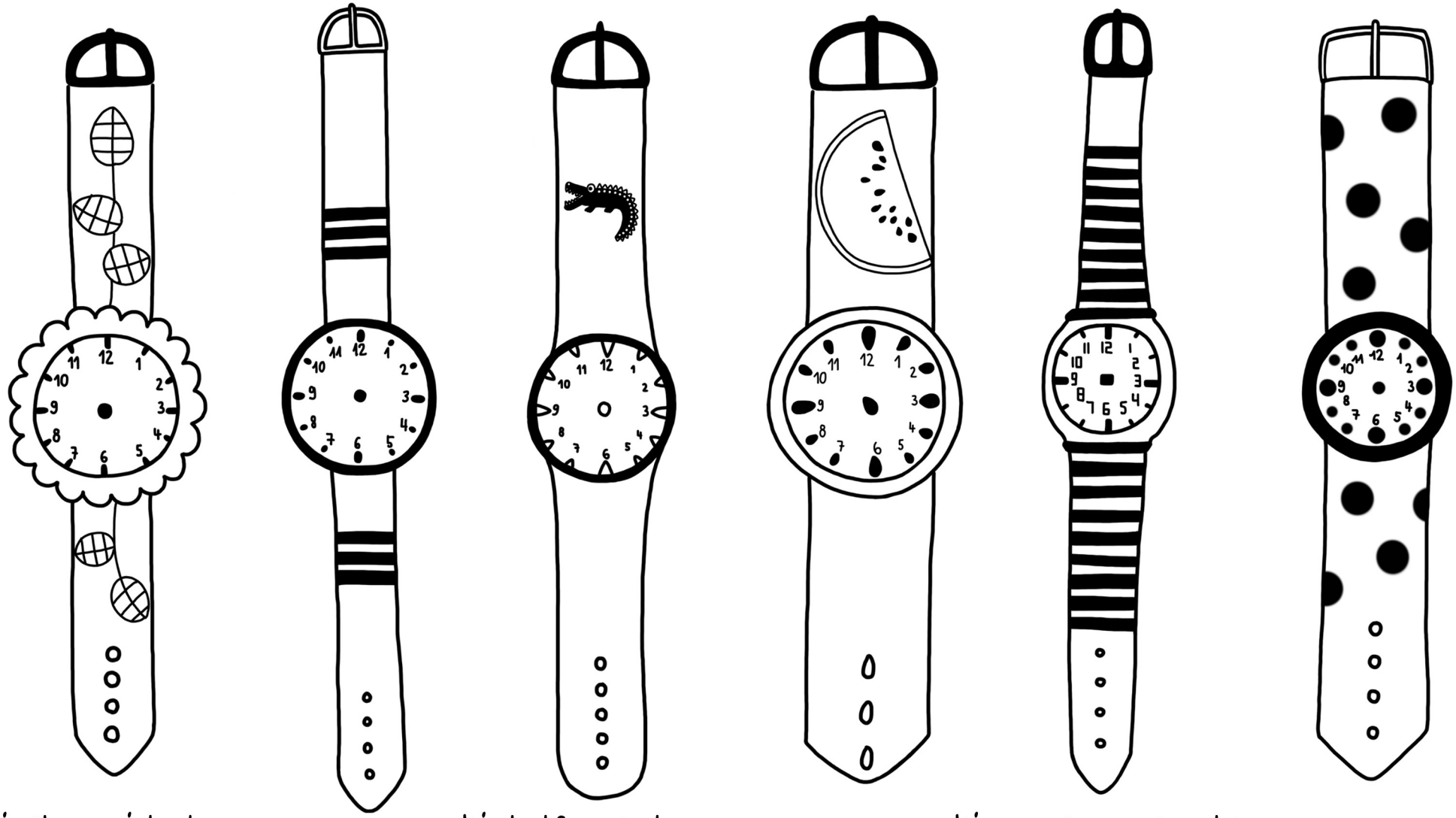

Read the times. Draw the handles.

It's three o'clock.

It's half past eleven.

It's quarter past eight.

It's quarter to six.

It's quarter to two.

It's half past one.

SCHULKATER
www.schulkater.de
Die Schriftart 'Grundschrift' entstammt der Lernsoftware Mathematik von Christian Uff.
www.lernsoftware-mathematik.de/?p=1167
Illustrationen Katharina Noem

What's the time? – digital watches

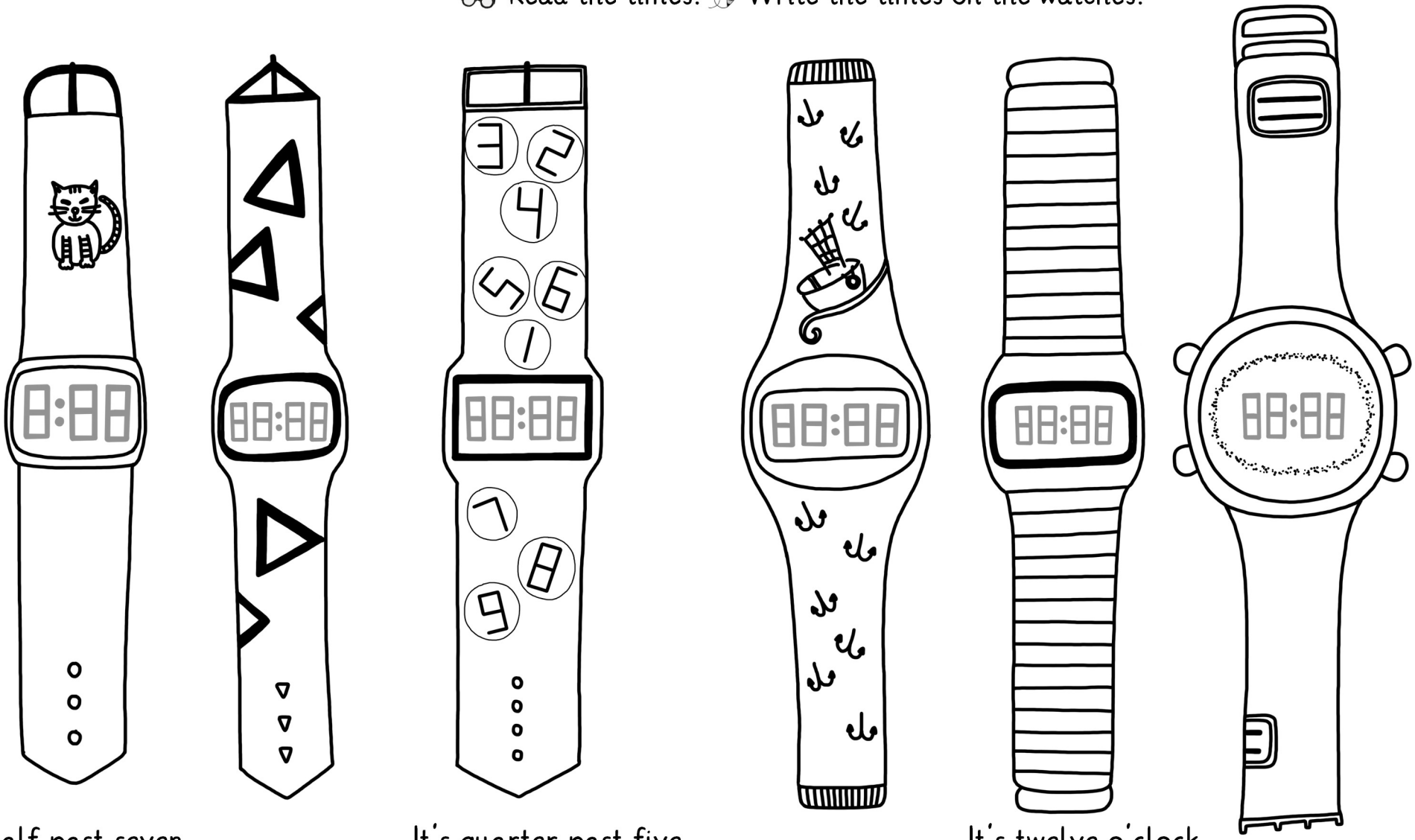

Read the times. Write the times on the watches.

It's half past seven.

It's quarter past five.

It's twelve o'clock.

It's quarter past four.

It's quarter to eleven.

It's quarter to ten.

SCHULKATER
www.schulkater.de
Die Schriftart 'Grundschrift' entstammt der Lernsoftware Mathematik von Christian Uff.
www.lernsoftware-mathematik.de/?p=1167
Illustrationen Katharina Noem