What's the time? "half past"

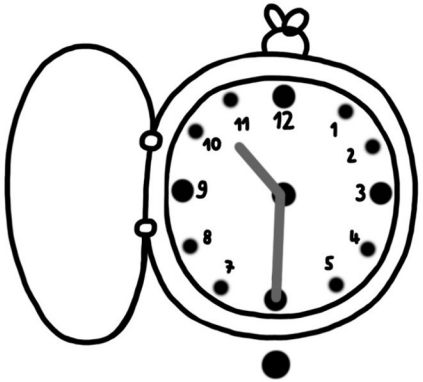

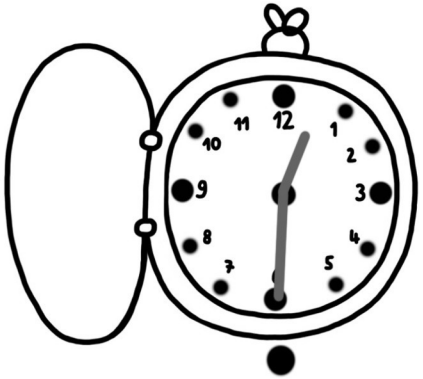

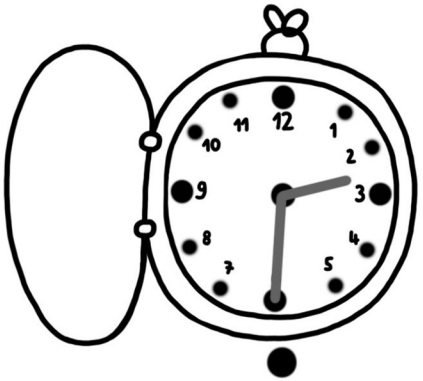

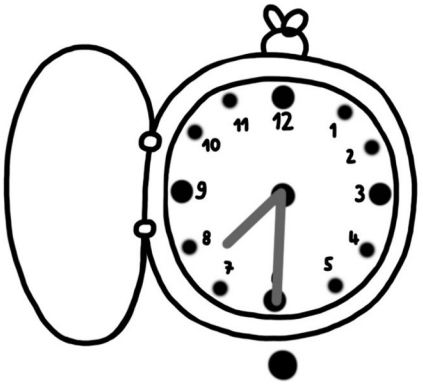

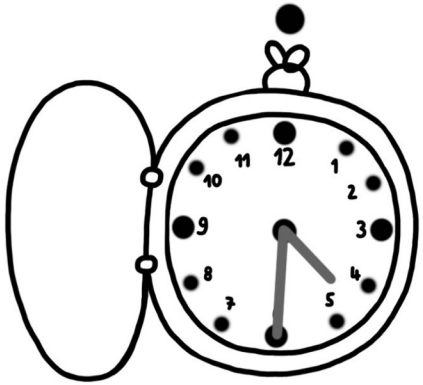

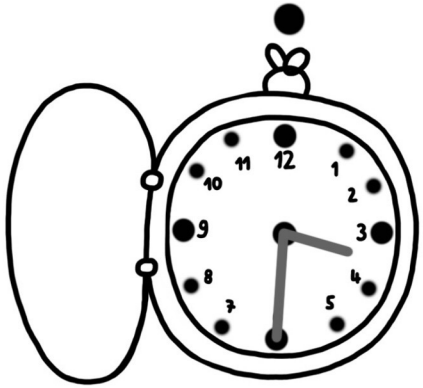

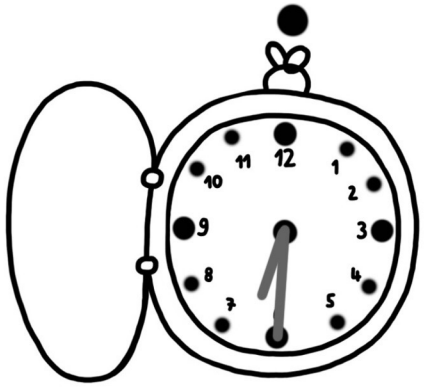

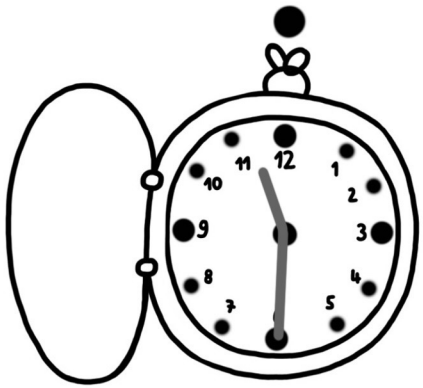

Connect pocket watches and times.

It's half past seven. It's half past two. It's half past twelve. It's half past ten.

It's half past three. It's half past four. It's half past eleven. It's half past six.

SCHULKATER
www.schulkater.de
Die Schriftart 'Grundschrift' entstammt der Lernsoftware Mathematik von Christian Uff.
www.lernsoftware-mathematik.de/?p=1167
Illustrationen Katharina Noem

What's the time? "half past"

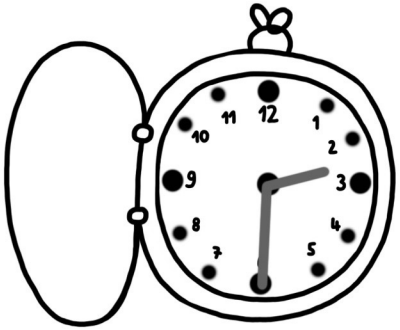

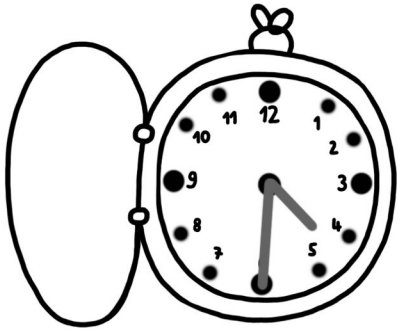

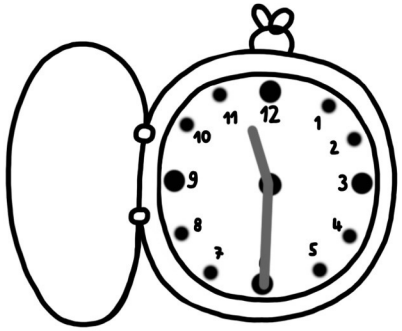

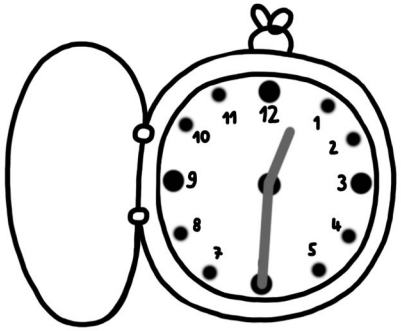

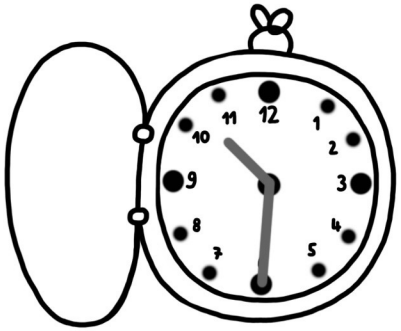

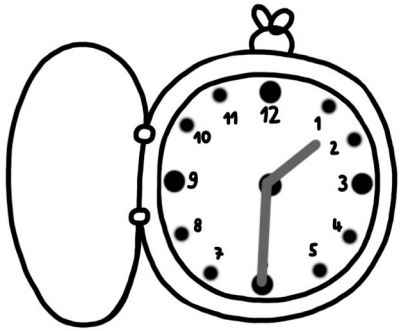

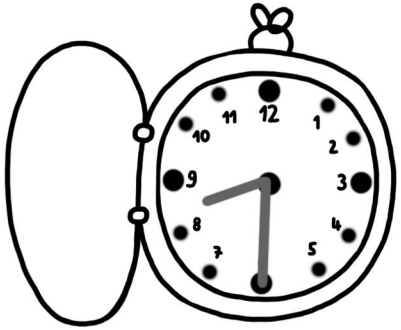

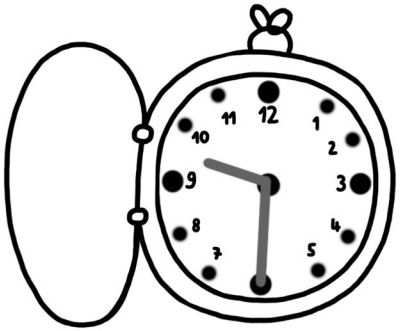

Write the correct time under each pocket watch.

SCHULKATER
www.schulkater.de
Die Schriftart 'Grundschrift' entstammt der Lernsoftware Mathematik von Christian Urff.
www.lernsoftware-mathematik.de/?p=1167
Illustrationen Katharina Naem

What's the time? "quarter past" or "quarter to"

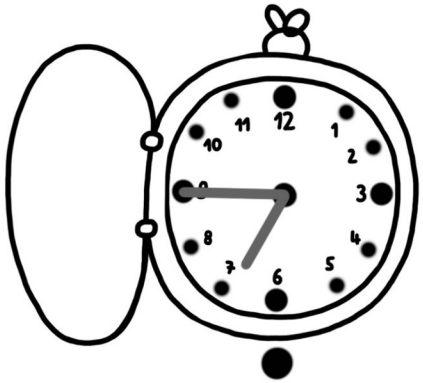

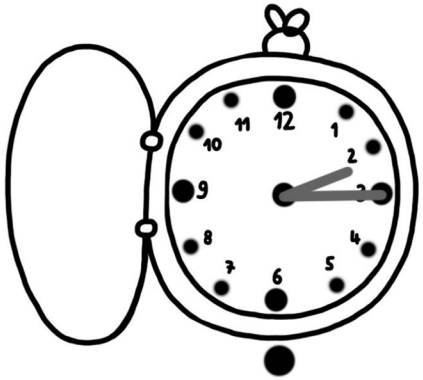

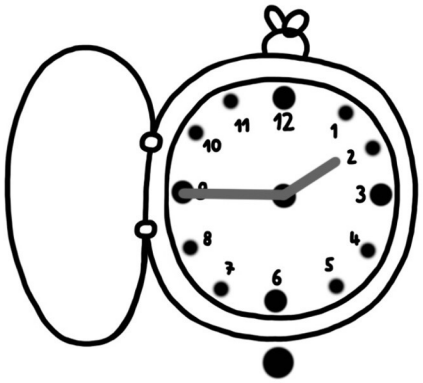

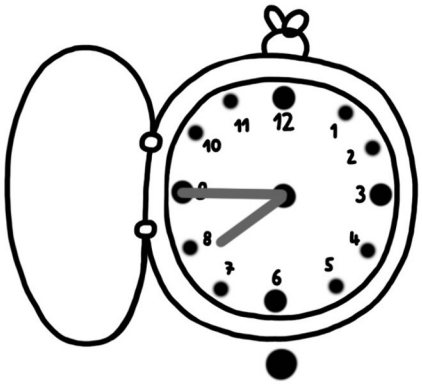

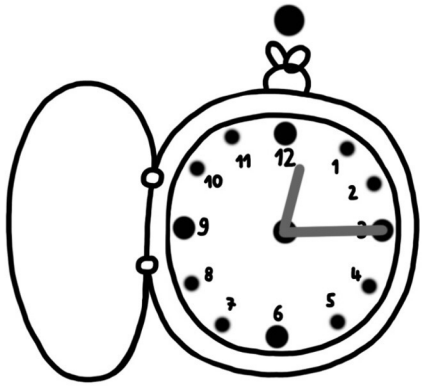

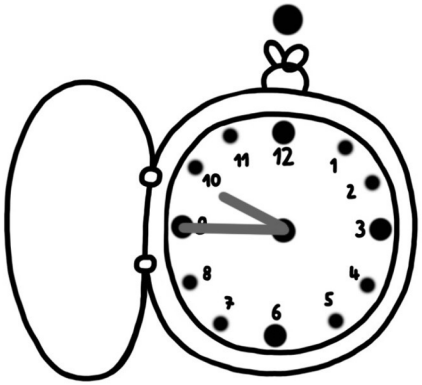

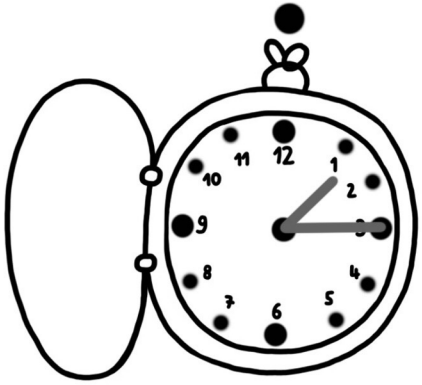

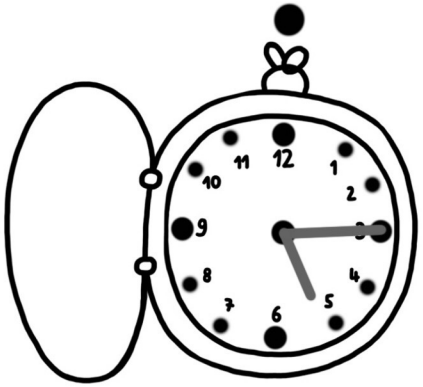

Connect pocket watches and times.

It's quarter past two. It's quarter to two. It's quarter to eight. It's quarter to seven.

It's quarter to ten. It's quarter past five. It's quarter past twelve. It's quarter past one.

SCHULKATER
www.schulkater.de
Die Schriftart 'Grundschrift' entstammt der Lernsoftware Mathematik von Christian Urff.
www.lernsoftware-mathematik.de/?p=1167
Illustrationen Katharina Naem

What's the time? "quarter past" or "quarter to"

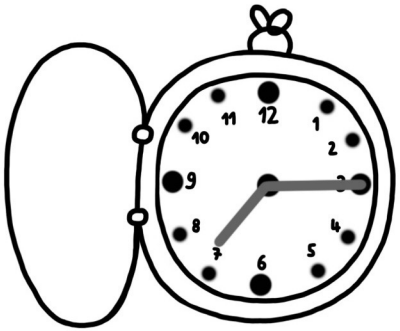

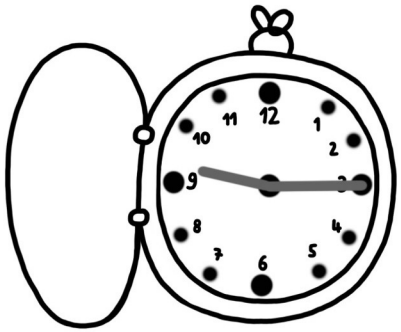

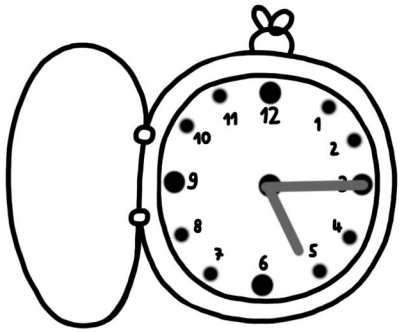

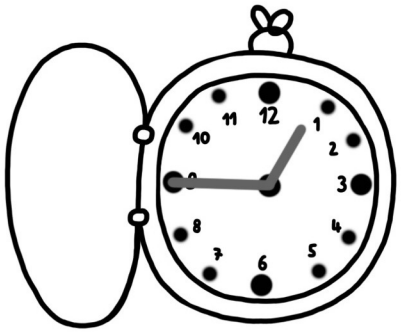

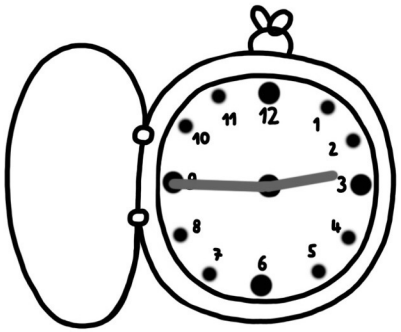

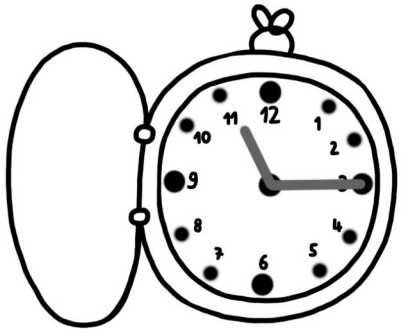

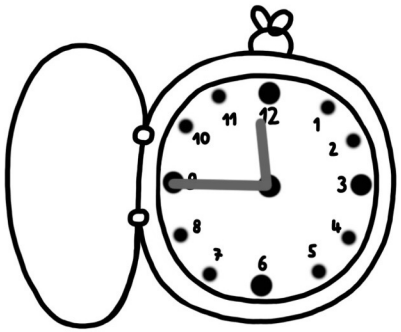

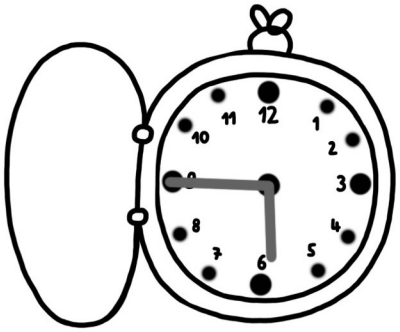

Write the correct time under each pocket watch.

SCHULKATER
www.schulkater.de
Die Schriftart 'Grundschrift' entstammt der Lernsoftware Mathematik von Christian Urff.
www.lernsoftware-mathematik.de/?p=1167
Illustrationen Katharina Naem